1

Peningapúkinn

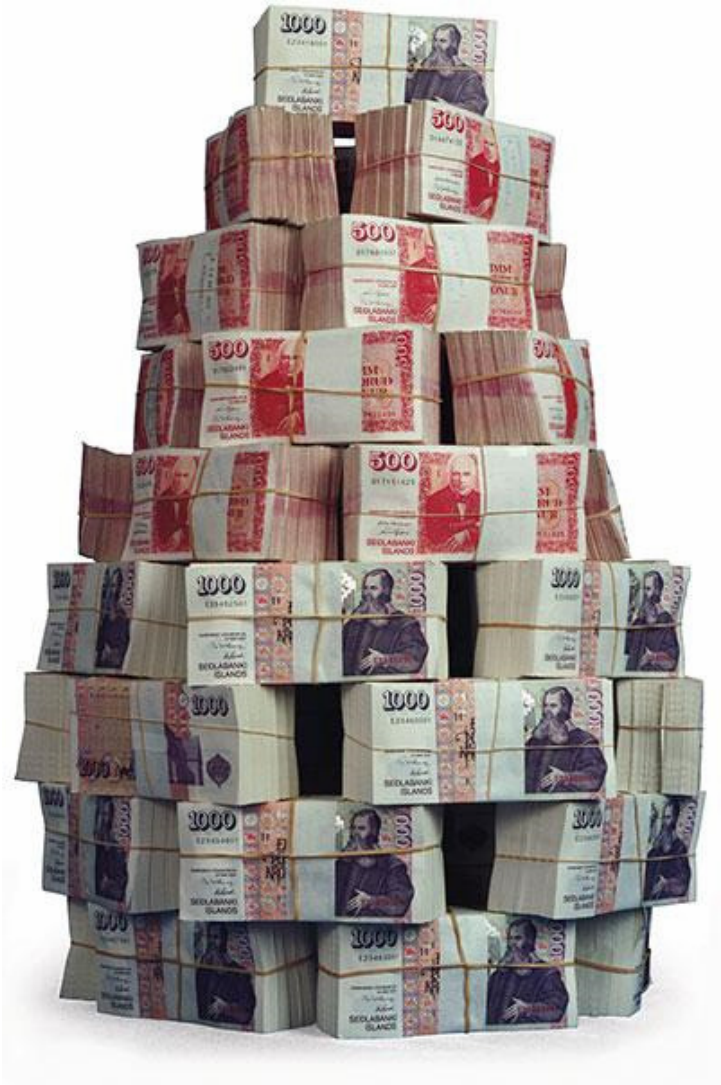

© Setrið í Sunnulækjarskóla

Hvaða peningar eiga að vera í hringjunum?

5=

5 =

2 =

6 =

10 =

Hvaða peningar eiga að vera í hringjunum?

6 =

6 =

3 =

7 =

5 =

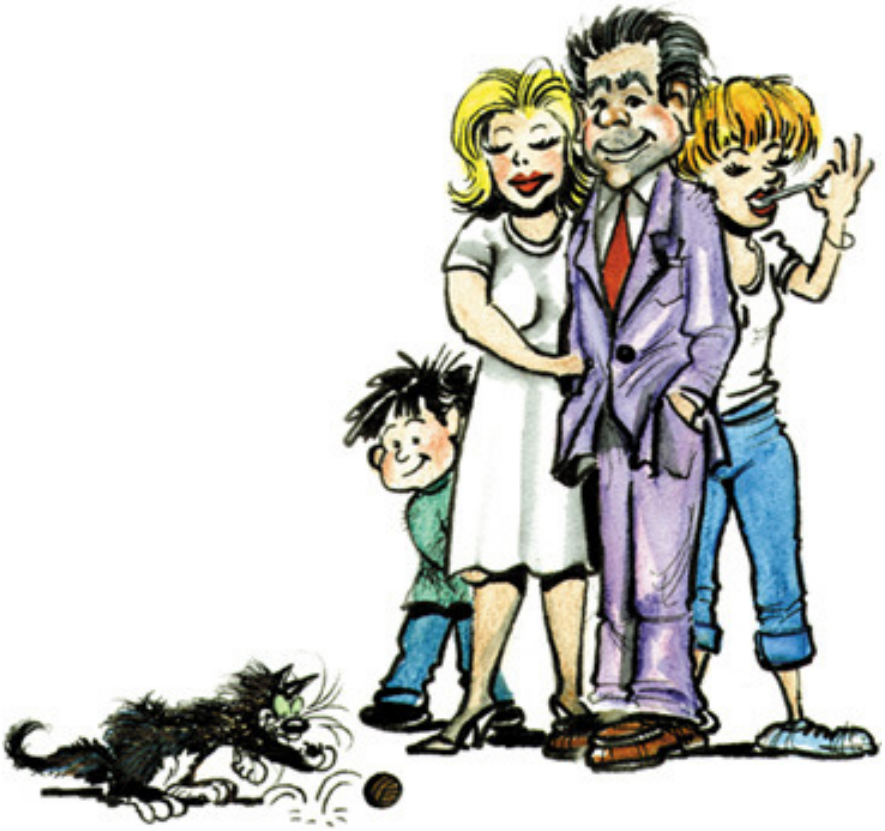

Ég held að það sé ekki rétt reiknað

Mamma kennarinn minn segir að 2 + 2 + 2 séu 8.

Nei auðvitað ekki. 2 bein + 2 bein + 2 bein eru _____bein.

Hvaða peningar eiga að vera í hringjunum?

3 =

4 =

5 =

10

11 =

Hvaða peningar eiga að vera í hringjunum?

10 =

8 =

10 =

20 =

30 =

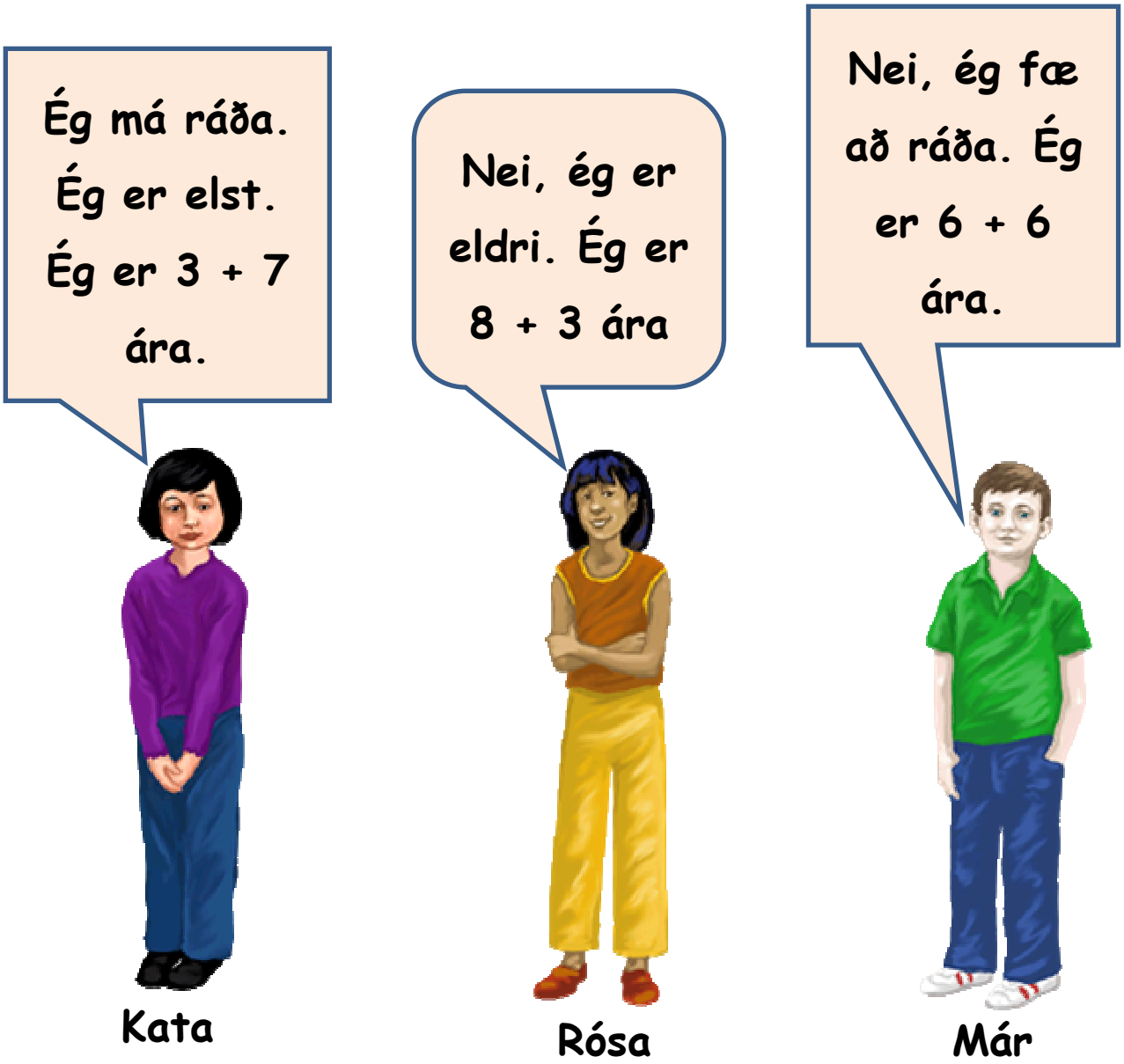

Hver er elstur af krökkunum?

Svar:_____

Sem er _____ ára.

Hinir krakkarnir eru _____ og _____ ára.

Hvaða peningar eiga að vera í hringjunum?

30 =

10 =

15 =

20 =

25 =

Hvaða peningar eiga að vera í hringjunum?

35 =

40 =

30 =

25 =

25 =

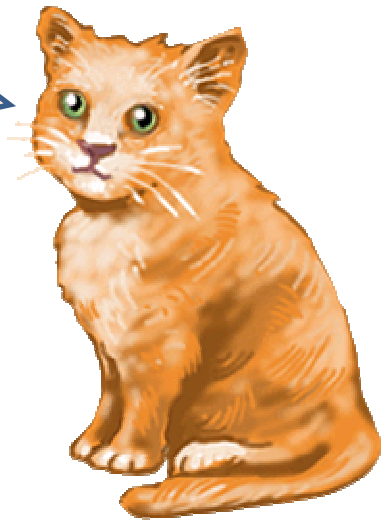

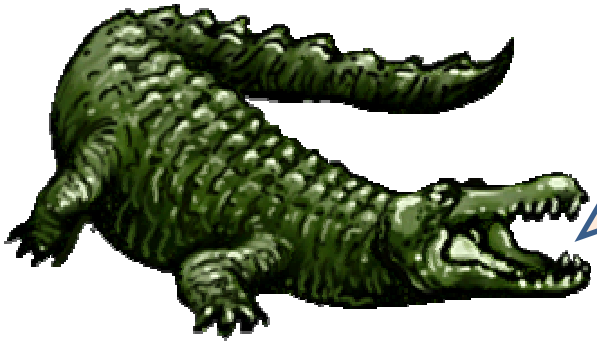

Í dag er sunnudagur og á morgun er mánudagur.
Hvaða dagur kemur á eftir mánudegi?

Það er:

_____

Svo kemur:

_____

Hvaða peningar eiga að vera í hringjunum?

6 =

13 =

15 =

17 =

21 =

Hvaða peningar eiga að vera í hringjunum?

31 =

26 =

12 =

13 =

14 =

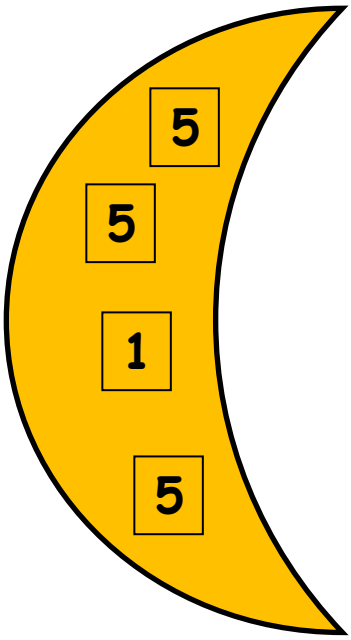

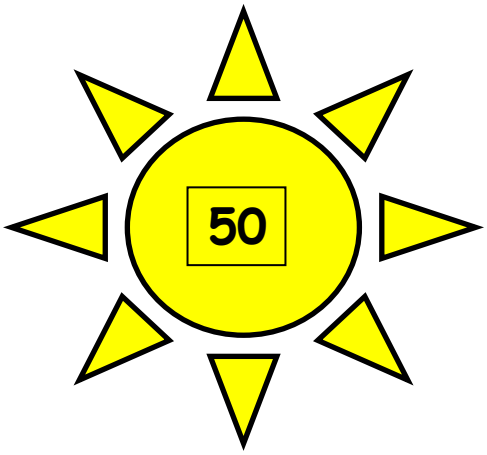

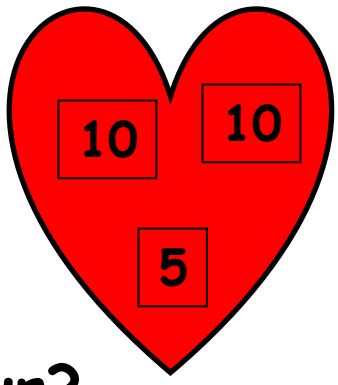

Hver er ríkastur?

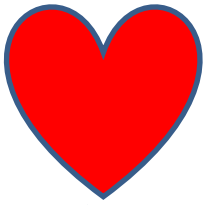

á _____ kr.

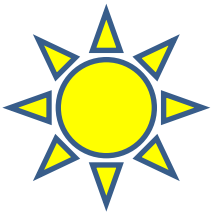

á _____ kr.

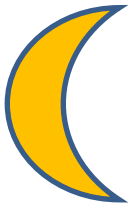

á _____ kr.

Hver á þá mest af peningum? _____

Klippið peningana út og límið á rétta staði í verkefnunum.

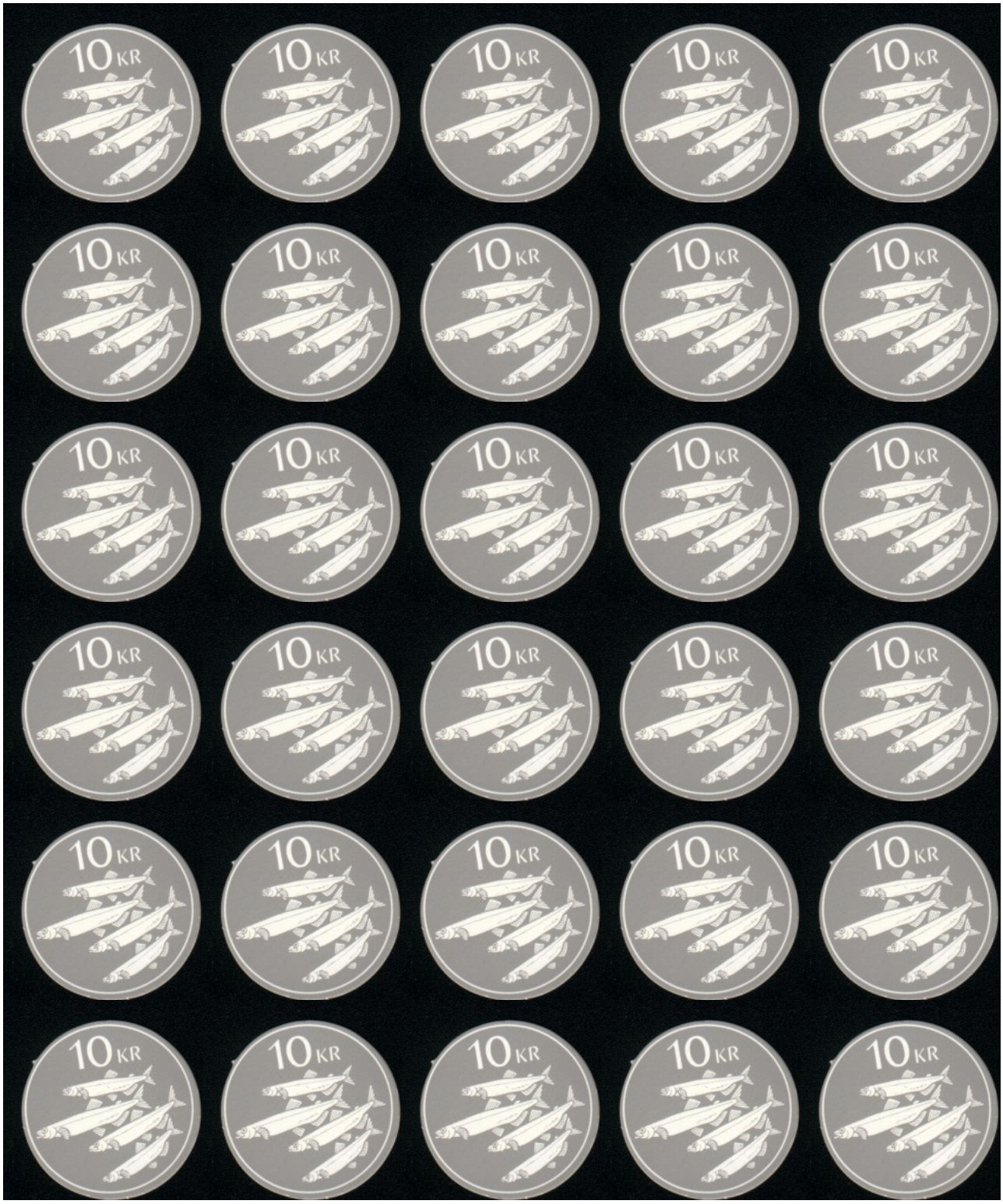

Klippið peningana út og límið á rétta staði í verkefnunum.

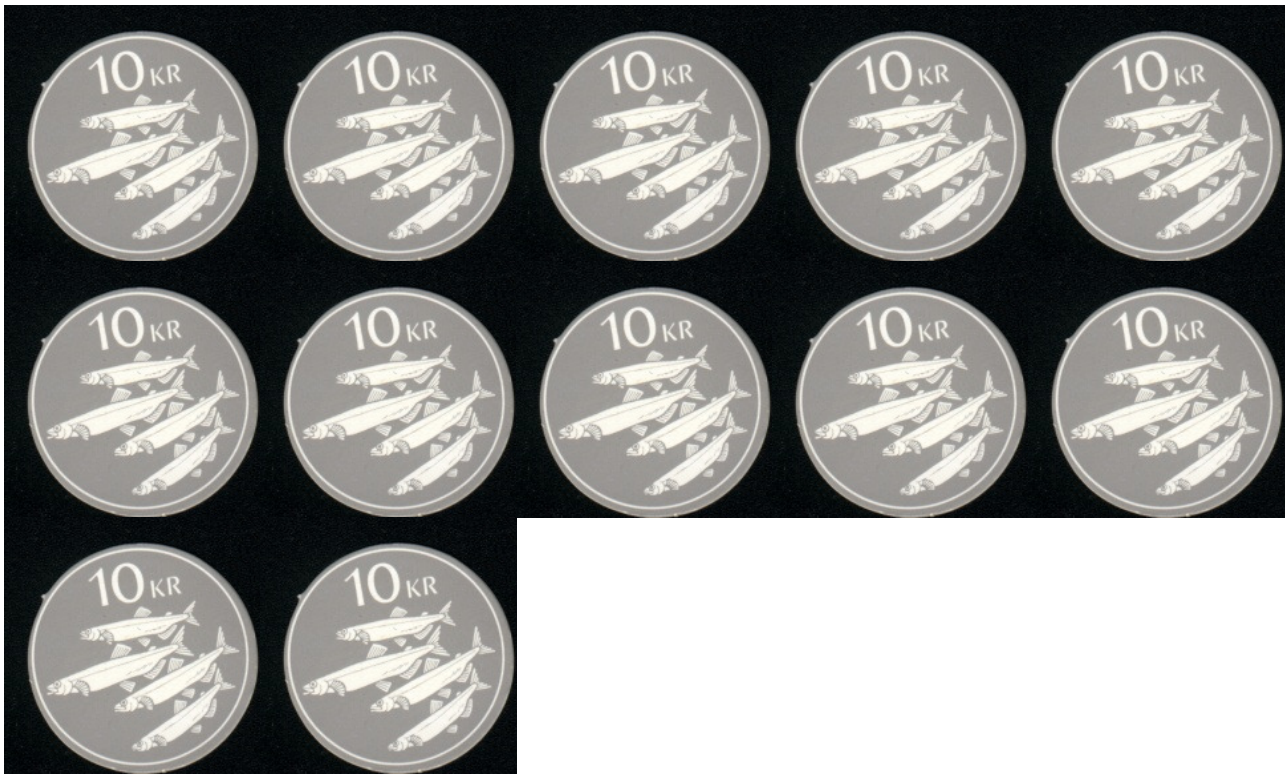

Klippið peningana út og límið á rétta staði í verkefnunum.

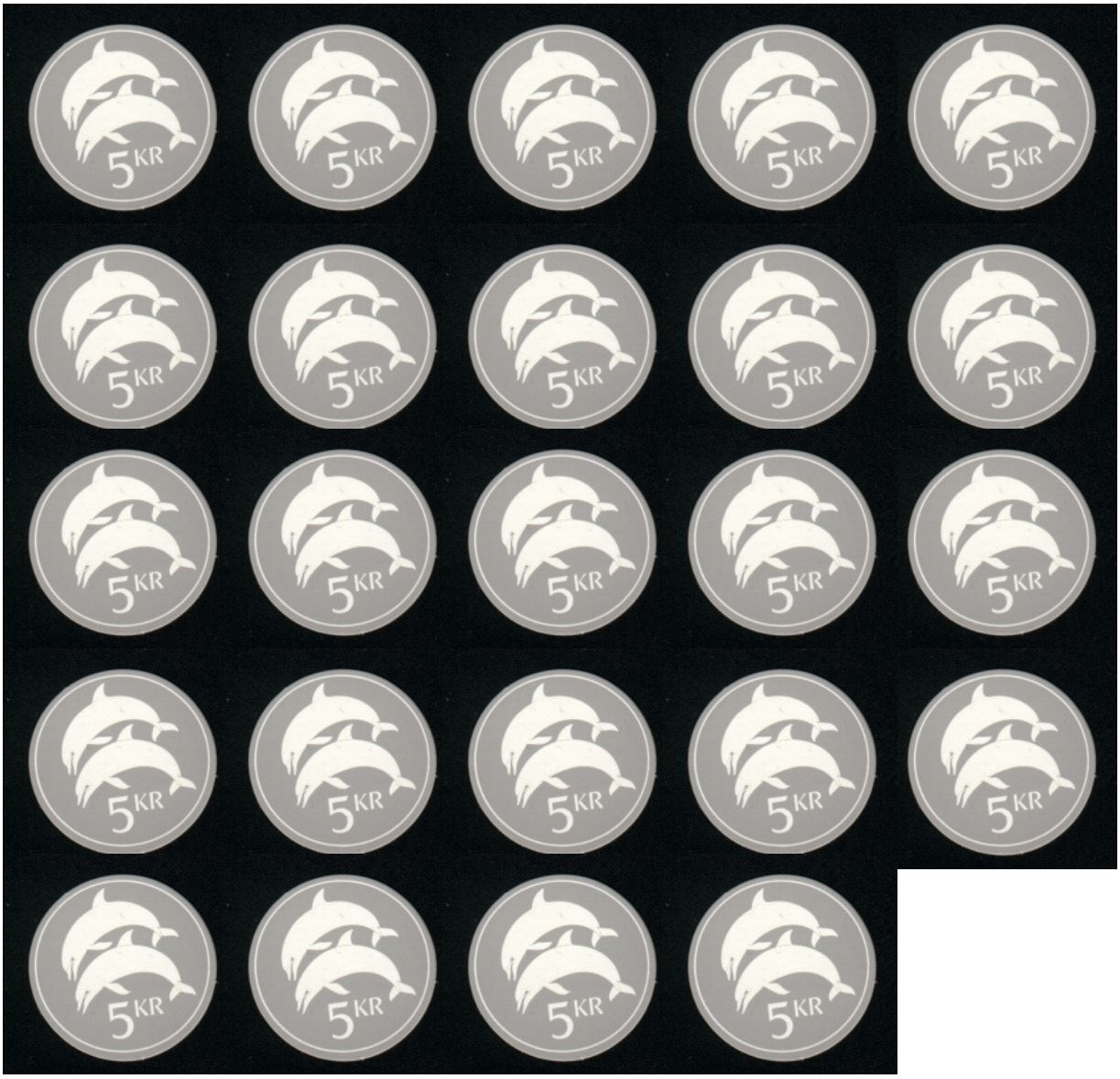

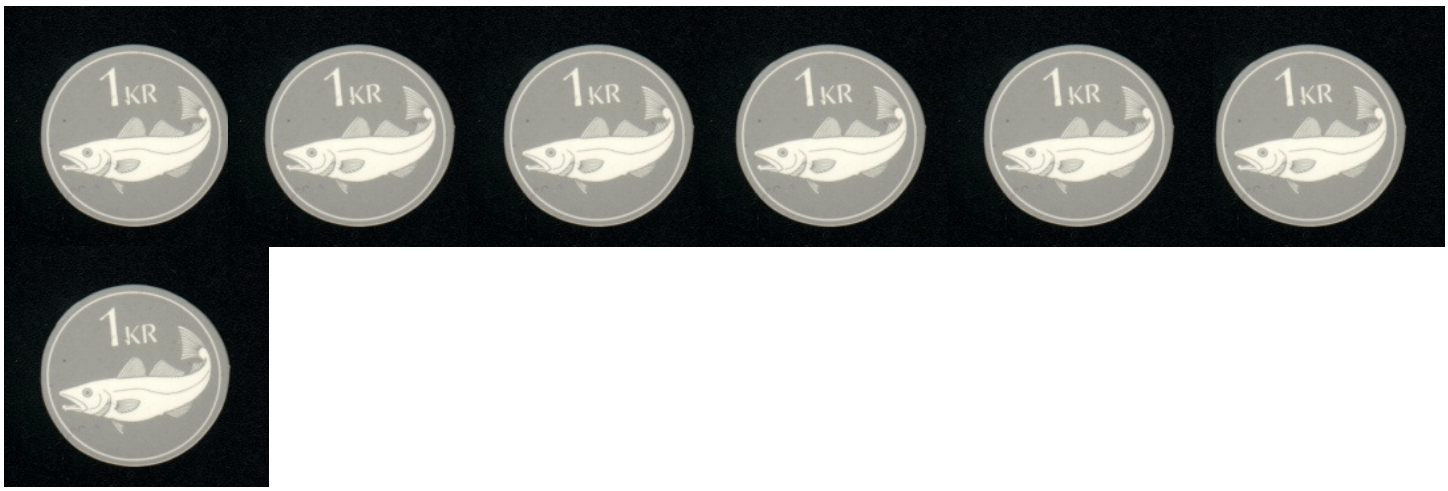

Klippið peningana út og límið á rétta staði í verkefnunum.

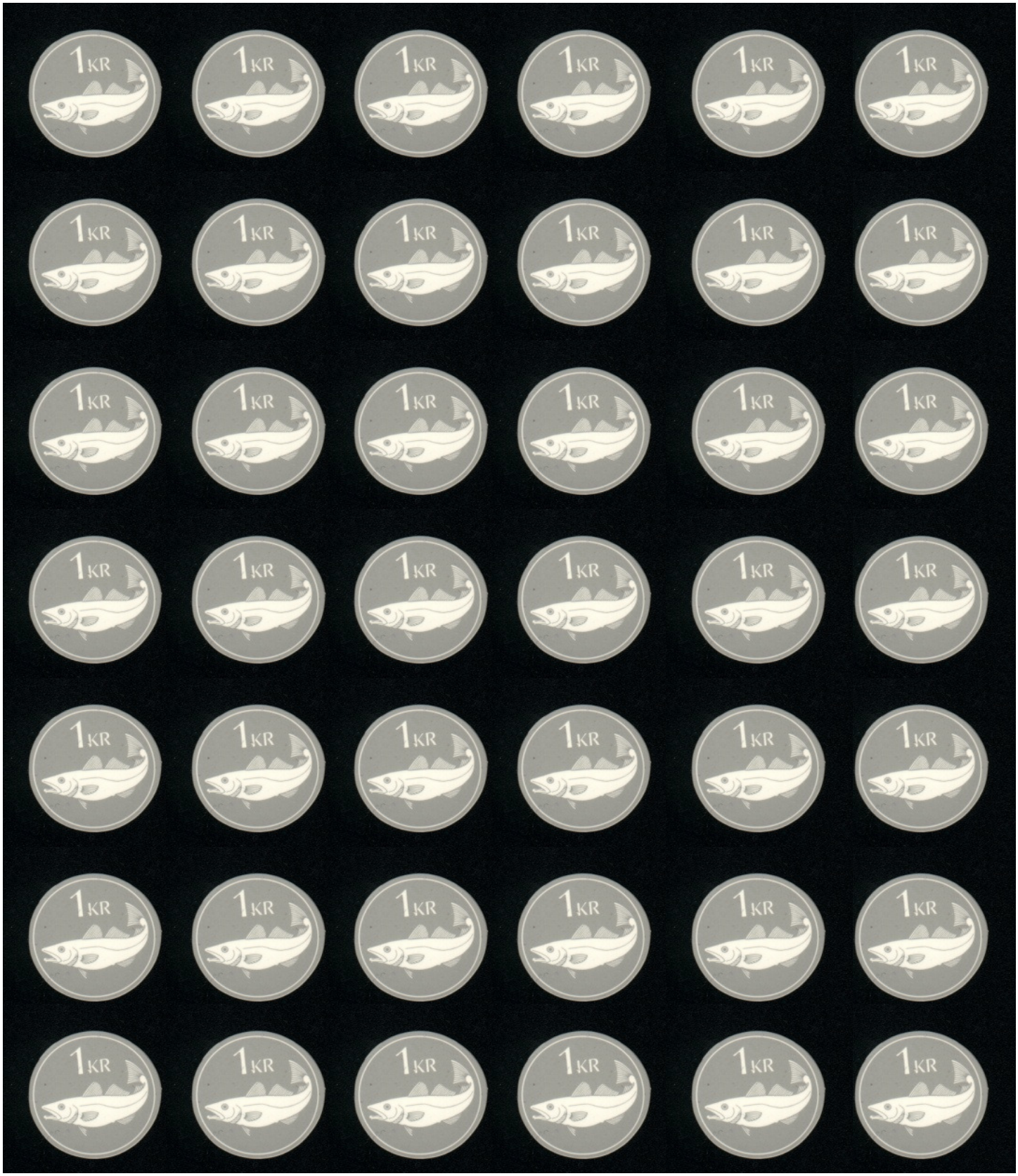